Telling Time to The Minute (A)

Instructions: Can you tell time to the minute?

1) 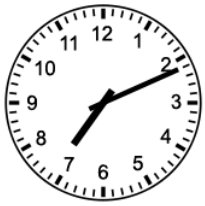

_____

2) 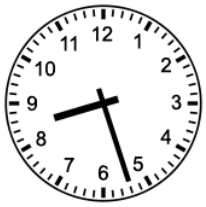

_____

3) 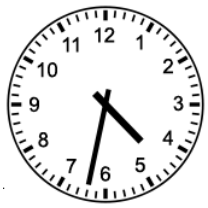

_____

4) 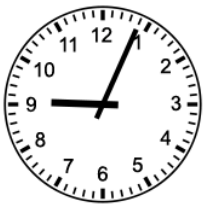

_____

5) 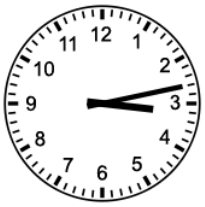

_____

6) 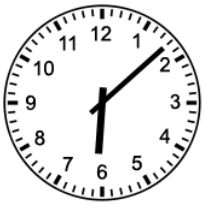

_____

7) 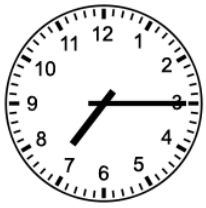

_____

8) 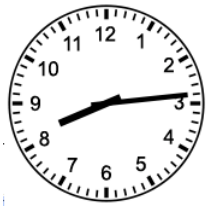

_____

9) 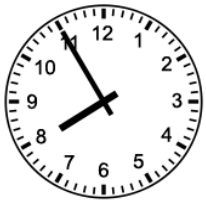

_____

10) 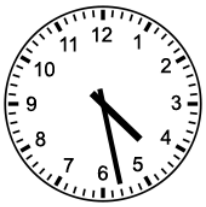

_____

Telling Time to The Minute Answer (A)

Instructions: Can you tell time to the minute?

1) 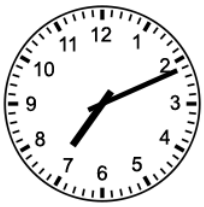

7:11

2) 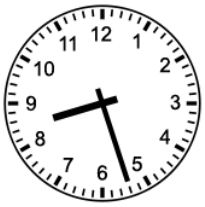

8:27

3) 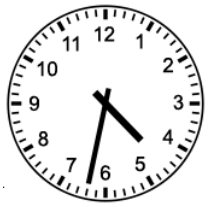

4:32

4) 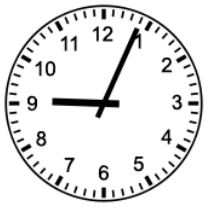

9:04

5) 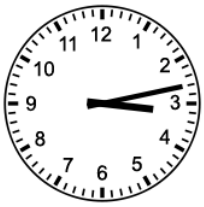

3:13

6) 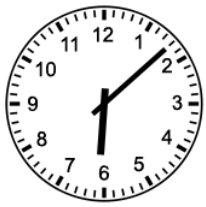

6:08

7) 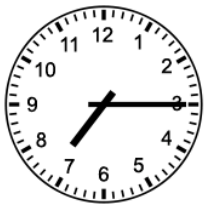

7:15

8) 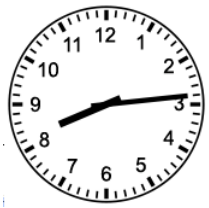

8:14

9) 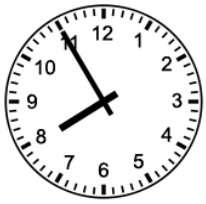

7:55

10) 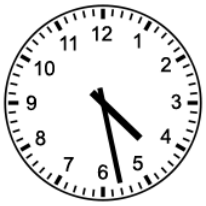

4:28